Cambridge Assessment International Education

Cambridge IGCSE™

CANDIDATE NAME	

CENTRE NUMBER						CANDIDATE NUMBER				

0123456789

MATHEMATICS **0580/03**

Paper 3 Calculator (Core) **For examination from 2025**

SPECIMEN PAPER **1 hour 30 minutes**

You must answer on the question paper.

You will need: Geometrical instruments

INSTRUCTIONS

- Answer **all** questions.
- Use a black or dark blue pen. You may use an HB pencil for any diagrams or graphs.
- Write your name, centre number and candidate number in the boxes at the top of the page.
- Write your answer to each question in the space provided.
- Do **not** use an erasable pen or correction fluid.
- Do **not** write on any bar codes.
- You should use a scientific calculator where appropriate.
- You may use tracing paper.
- You must show all necessary working clearly.
- Give non-exact numerical answers correct to 3 significant figures, or 1 decimal place for angles in degrees, unless a different level of accuracy is specified in the question.
- For π, use either your calculator value or 3.142.

INFORMATION

- The total mark for this paper is 80.
- The number of marks for each question or part question is shown in brackets [ ].

This document has **20** pages.

© Cambridge University Press & Assessment 2022

List of formulas

Area, A, of triangle, base b, height h.	$A = \frac{1}{2}bh$
Area, A, of circle of radius r.	$A = \pi r^2$
Circumference, C, of circle of radius r.	$C = 2\pi r$
Curved surface area, A, of cylinder of radius r, height h.	$A = 2\pi rh$
Curved surface area, A, of cone of radius r, sloping edge l.	$A = \pi rl$
Surface area, A, of sphere of radius r.	$A = 4\pi r^2$
Volume, V, of prism, cross-sectional area A, length l.	$V = Al$
Volume, V, of pyramid, base area A, height h.	$V = \frac{1}{3}Ah$
Volume, V, of cylinder of radius r, height h.	$V = \pi r^2 h$
Volume, V, of cone of radius r, height h.	$V = \frac{1}{3}\pi r^2 h$
Volume, V, of sphere of radius r.	$V = \frac{4}{3}\pi r^3$

© Cambridge University Press & Assessment 2022

1 The pictogram shows the number of text messages sent by five students in one day.

Name of student	Number of text messages
Kira	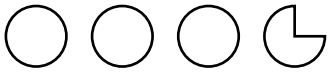
Matt	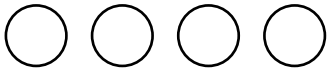
Dani	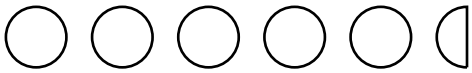
Hana	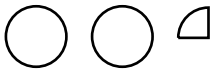
Ramos	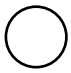

Key: 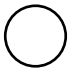 represents ..... text messages

(a) Kira sent 15 text messages.

Complete the key. [1]

(b) Find the number of text messages sent by Hana.

..... [1]

2 Write down all the factors of 68.

..... [2]

© Cambridge University Press & Assessment 2022

3 Insert one pair of brackets to make this statement correct.

$$4 \times 6 - 2 + 1 = 17$$

[1]

4 Write down the reciprocal of 4.

..... [1]

5 Find the value of

(a) 24^2

..... [1]

(b) $\sqrt[3]{2197}$.

..... [1]

6 The lowest temperature recorded at Scott Base in Antarctica is –57.0 °C.
The highest temperature recorded at Scott Base is 63.8 °C more than this.

Calculate the highest temperature recorded at Scott Base.

..... °C [1]

7 Lee changes \$450 into euros.
The exchange rate is \$1 = 0.8476 euros.

Calculate the amount in euros that Lee receives.

..... euros [1]

© Cambridge University Press & Assessment 2022

8 $W = \frac{t}{2}(7t - 4)$

Find the value of W when $t = 18$.

$W =$ ..... [2]

9 A triangle has sides 6 cm, 7 cm and 8 cm.

Using a ruler and compasses only, construct the triangle.
The 6 cm line has been drawn for you.
Show all your construction arcs.

[2]

10 Calculate.

$$\frac{13.7 + 14.02}{-0.31 + \sqrt[3]{15.625}}$$

Give your answer correct to 2 decimal places.

..... [2]

© Cambridge University Press & Assessment 2022

11

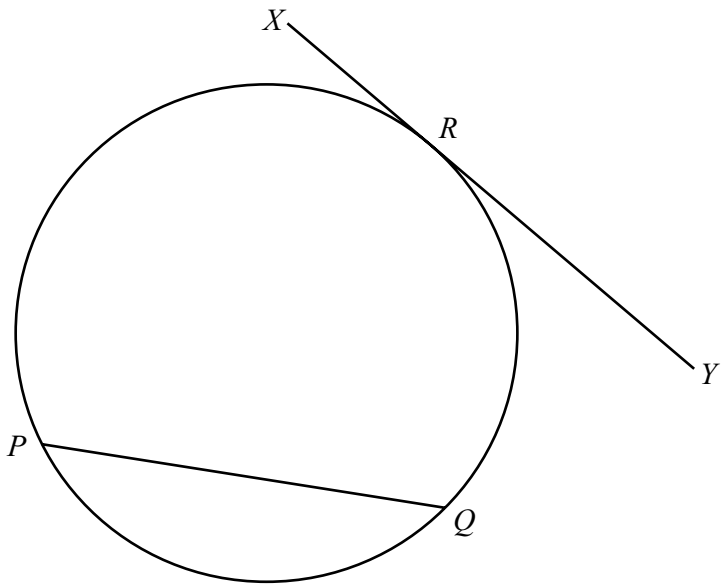

NOT TO SCALE

(a) The line XY touches the circle at the point R.

Write down the mathematical name for the line XY.

..... [1]

(b) Points P and Q lie on the circle.

Write down the mathematical name for the line PQ.

..... [1]

(c) The area of the circle is $43.5\,\text{cm}^2$.

Calculate the radius of the circle.

..... cm [2]

(d) The diameter of a different circle is 6.4 cm.

Calculate the circumference of this circle.
Give your answer in millimetres.

..... mm [3]

12 The stem-and-leaf diagram shows the scores of each of 27 students in a test.

2	8	8	9						
3	2	5	6	6	7	8	8		
4	0	1	1	2	3	4	6	7	9
5	1	3	4	5	5	7	8		
6	2								

Key: 2|8 represents a score of 28

(a) Find the range of the scores.

..... [1]

(b) When the score for another student is included in the diagram the new range is 38.

Find the two possible scores for this student.

..... , ... [2]

© Cambridge University Press & Assessment 2022

Question 13 is printed on the next page.

13

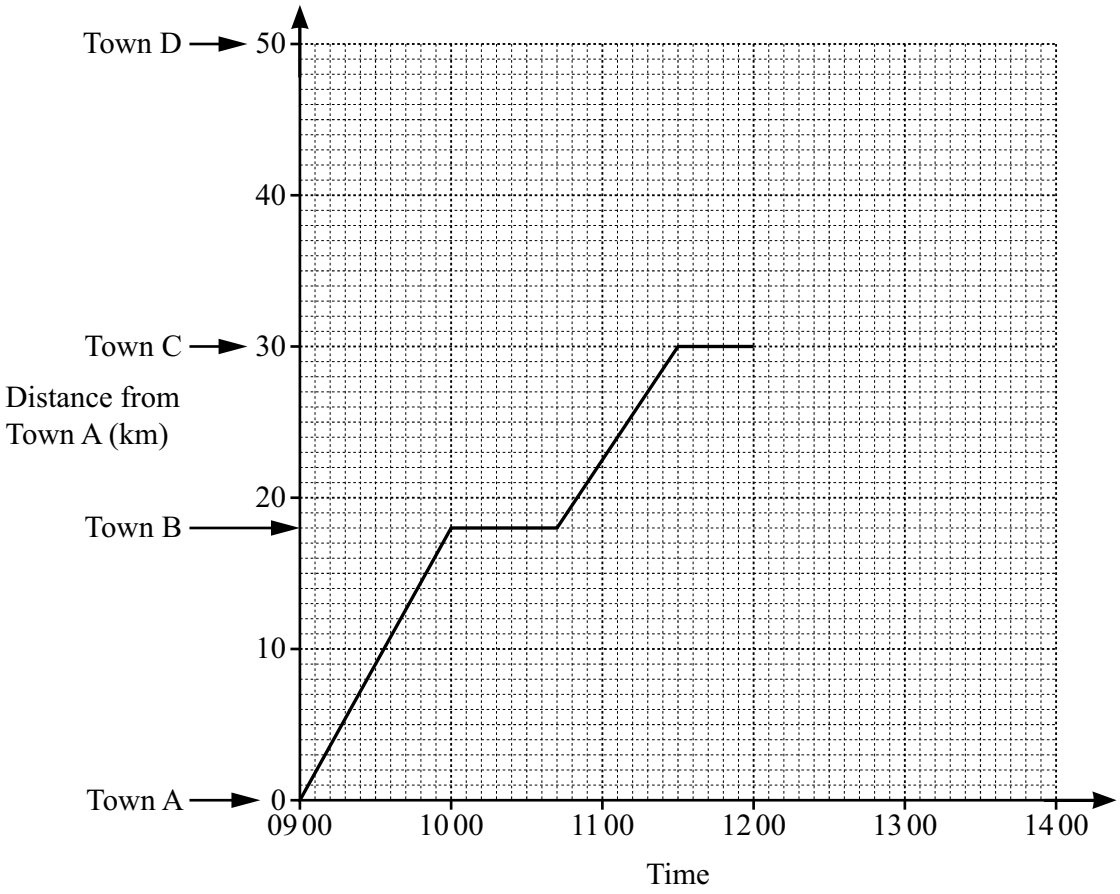

Jason leaves Town A at 09 00 and cycles to Town C.
The travel graph shows Jason's journey.

(a) Find Jason's average speed, in kilometres per hour, from Town A to Town B.

..... km/h [1]

(b) Jason leaves Town C at 12 00.
Jason continues to Town D at a constant speed of 15 kilometres per hour.

(i) Calculate the time Jason takes to travel from Town C to Town D.
Give your answer in hours and minutes.

..... h ..... min [2]

(ii) On the travel graph, complete Jason's journey. [1]

© Cambridge University Press & Assessment 2022

(c) Find the total time, in minutes, that Jason stopped between Town A and Town D.

..... min [1]

(d) Calculate Jason's overall average speed, in kilometres per hour, from Town A to Town D.

..... km/h [3]

(e) Lisa leaves Town C at 11 00 and arrives at Town A at 13 42.
Lisa cycles at a constant speed on the same road as Jason, without stopping.

(i) Draw a line on the travel graph to show Lisa's journey. [2]

(ii) Find the distance from Town A when Lisa and Jason pass each other.

..... km [1]

© Cambridge University Press & Assessment 2022

14 (a)

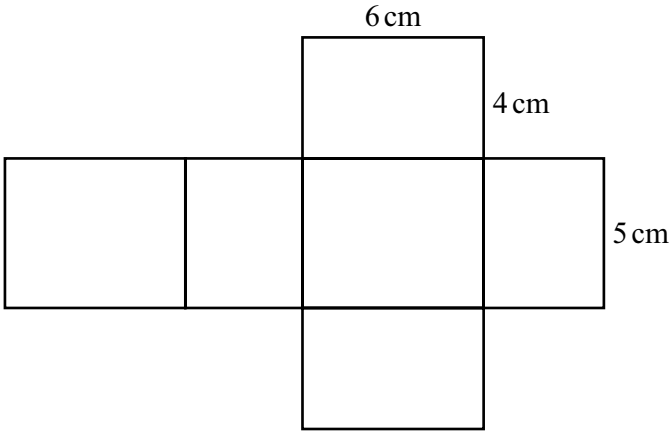

NOT TO SCALE

The diagram shows the net of a cuboid.

(i) Find the volume of the cuboid.

..... cm^3 [2]

(ii) Show that the total surface area of the cuboid is $148\,cm^2$.

[2]

(iii) Calculate the total length of the edges of the cuboid.

..... cm [2]

© Cambridge University Press & Assessment 2022

(b)

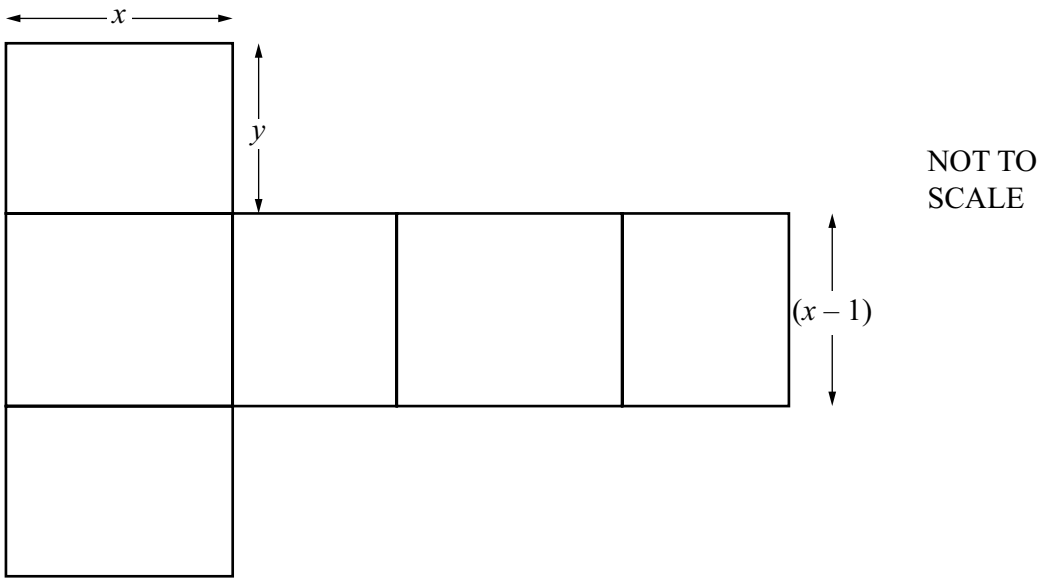

In this part, all measurements are in centimetres.

This is the net of a cuboid with edges of length x, y and $(x - 1)$.

Find an expression, in terms of x and y, for the perimeter of the net.
Give your answer in its simplest form.

..... [3]

15 A sphere has a surface area of $177\,cm^2$.

(a) Calculate the radius of the sphere.

..... cm [2]

(b) Calculate the volume of the sphere.

..... cm^3 [2]

© Cambridge University Press & Assessment 2022

16 Jo and Mira buy a shop.

(a) They pay for the shop in the ratio Jo : Mira = 7 : 15.
Mira pays \$84 000 more than Jo.

Work out how much they each pay.

Jo \$ .....

Mira \$ .....
[3]

(b) The shop makes a profit of \$56 000.
Jo receives 12% of the profit.
Mira receives \$14 000 of the profit.
The rest of the profit is put into a bank account.

(i) Calculate how much money Jo receives.

\$ ..... [1]

(ii) Calculate the amount put into the bank account as a percentage of the profit.

..... % [2]

(iii) Mira invests \$14 000 at a rate of 2.4% per year compound interest.

Calculate the value of this investment at the end of 4 years.

\$ ..... [2]

© Cambridge University Press & Assessment 2022

17 The number, N, is written as a product of its prime factors.

$N = 2^4 \times 3^2$

(a) Work out the value of N.

..... [1]

(b) Find the highest common factor (HCF) of 120 and N.

..... [2]

(c) Find the lowest common multiple (LCM) of 120 and N.

..... [1]

© Cambridge University Press & Assessment 2022

18 **(a)** These are the first five terms of a sequence.

$$7 \quad a \quad b \quad c \quad 31$$

In the sequence, the same number is added each time to obtain the next term.

Find the value of each of the terms a, b and c.

a = ...

b = ...

c = ...
[2]

(b) These are the first five terms of another sequence.

$$4 \quad 11 \quad 18 \quad 25 \quad 32$$

(i) Find the nth term of the sequence.

..... [2]

(ii) Show that 361 is a term in the sequence.

[2]

19 In a quiz, the mean score of each of 12 adults is 43.25 .
In the same quiz, the mean score of each of 16 children is 39.75 .

Calculate the mean score of the 28 people.

..... [3]

20 Luca walks at a speed of 5.4 kilometres per hour.

Write this speed in metres per second.

..... m/s [2]

© Cambridge University Press & Assessment 2022

21

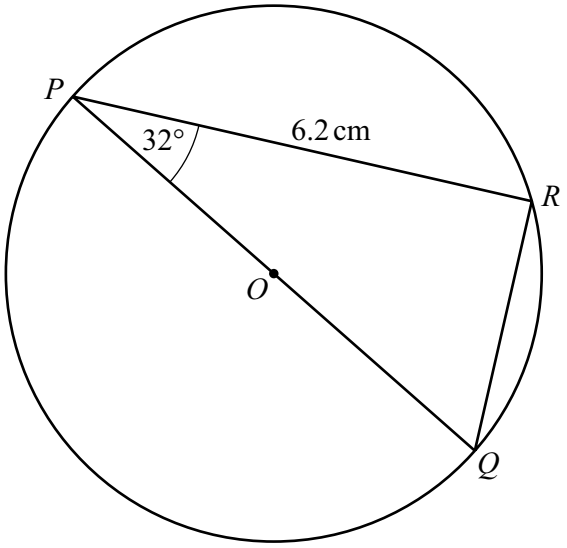

NOT TO SCALE

The diagram shows a circle, centre O, with diameter PQ.
R is a point on the circumference.

(a) Give a geometrical reason why angle PRQ is 90°.

..... [1]

(b) Calculate the length of PQ.

PQ = ... cm [3]

22

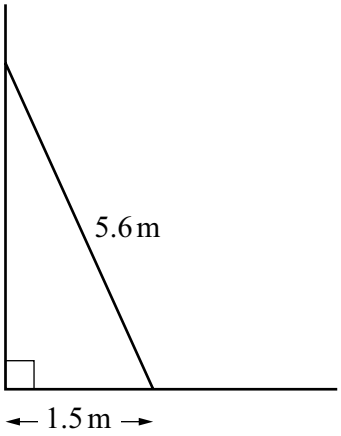

NOT TO SCALE

A ladder of length 5.6 m rests against a vertical wall.
The bottom of the ladder is 1.5 m from the bottom of the wall, on horizontal ground.

Calculate the distance from the top of the ladder to the base of the wall.

..... m [3]

Permission to reproduce items where third-party owned material protected by copyright is included has been sought and cleared where possible. Every reasonable effort has been made by the publisher (Cambridge University Press & Assessment) to trace copyright holders, but if any items requiring clearance have unwittingly been included, the publisher will be pleased to make amends at the earliest possible opportunity.

Cambridge Assessment International Education is part of Cambridge University Press & Assessment. Cambridge University Press & Assessment is a department of the University of Cambridge.

© Cambridge University Press & Assessment 2022